iAM RoadSmart
Oxfordshire Advanced Drivers

Tony Chalkly

National Observer

Virtual Meeting Quiz

Round 1 Highway Code

Round 1 Highway Code

Q1

When can you legally drive without wearing a seat belt?

Round 1 Highway Code

Q2

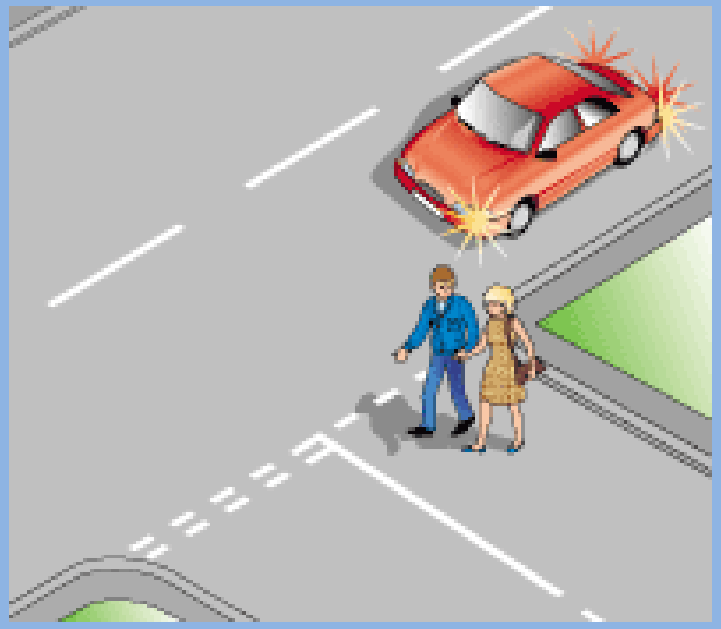

What action should you take turning left?

Round 1 Highway Code

Q3

When must sidelights be used?

Round 1 Highway Code

Q4

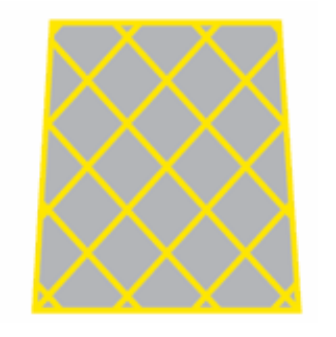

When can you enter a yellow box junction?

Round 1 Highway Code

Q5

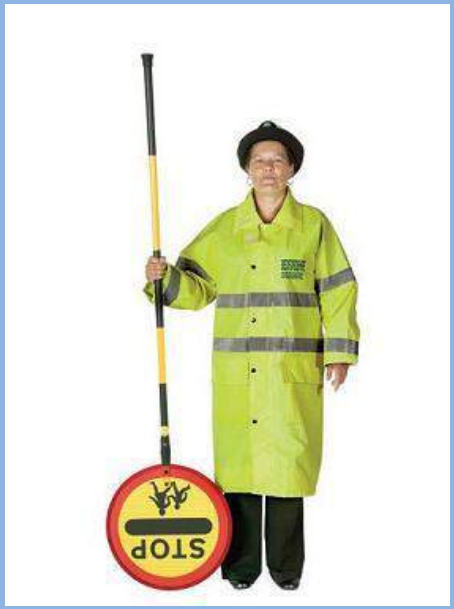

What message is being conveyed?

Round 1 Highway Code

Q6

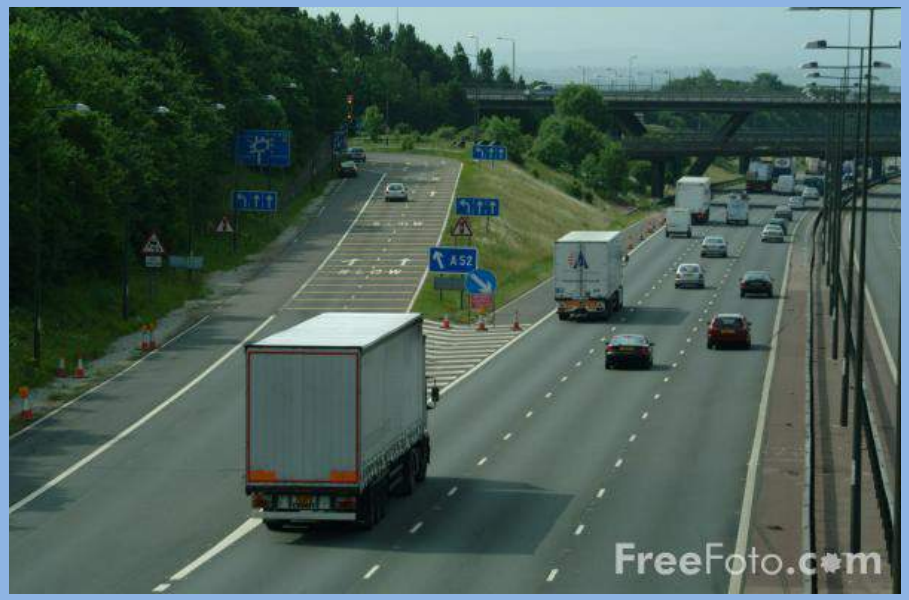

What is the speed limit here for a commercial vehicle over 7500Kg laden weight?

a) 56 mph

b) 60 mph

c) 65 mph

Round 1 Highway Code

Q7

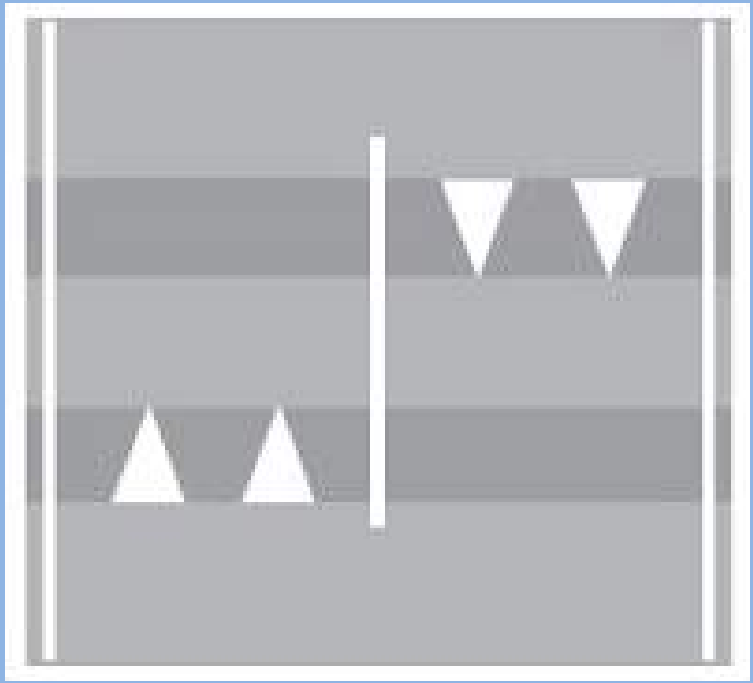

When is it not necessary to have the white triangles painted on the humps?

Round 1 Highway Code

Q8

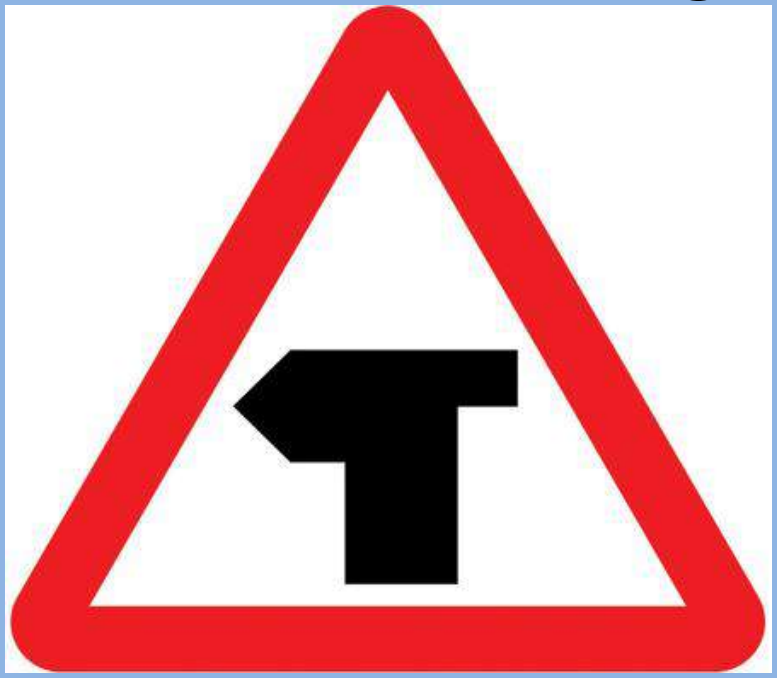

What is the meaning of this sign?

Round 1 Highway Code

Q9

How many different coloured studs on motorways and dual carriageways

Round 1 Highway Code

Q10

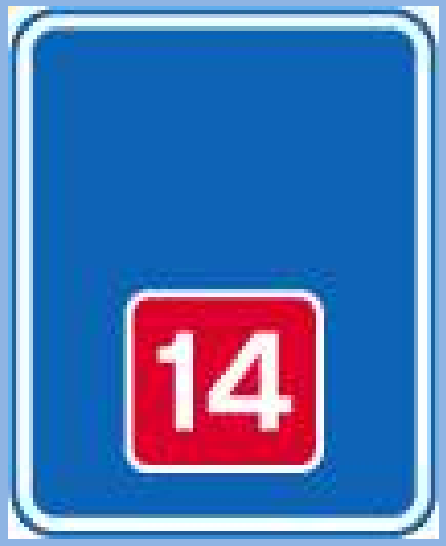

What information does this convey and to whom?

Round 1 Highway Code

Answers

Round 1 Highway Code

Q1

When can you legally drive without wearing a seat belt?

You don't need to wear a seat belt if you are:

- a driver who is reversing, or supervising a learner driver who is reversing
- in a vehicle being used for police, fire and rescue services
- a passenger in a trade vehicle and you're investigating a fault
- driving a goods vehicle on deliveries that is travelling no more than 50 metres between stops
- a licensed taxi driver who is 'plying for hire' or carrying passengers
- Medical Exemption Certificate

Round 1 Highway Code

Q2

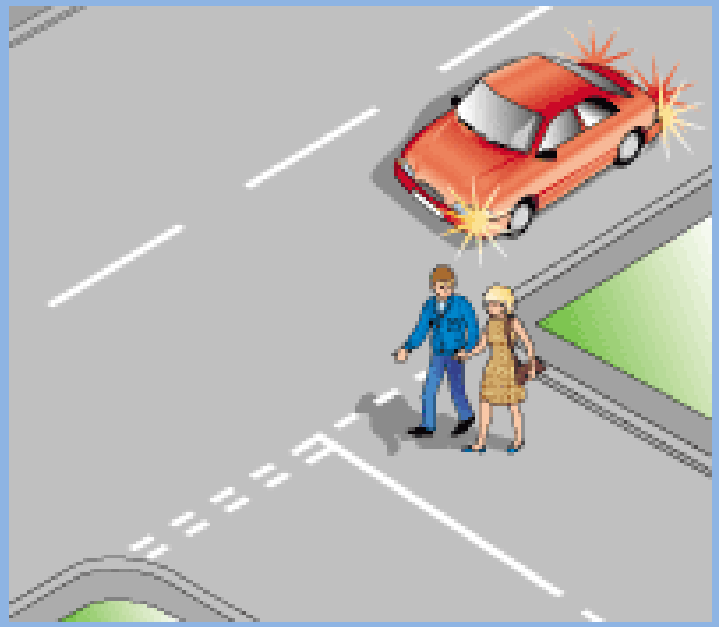

What action should you take turning left?

Rule 146

Take extra care at junctions. You should

- watch out for cyclists, motorcyclists and pedestrians as they are not always easy to see
- watch out for pedestrians crossing a road into which you are turning. If they have started to cross they have priority, so give way.

Round 1 Highway Code

Q3

When must sidelights be used?

Sidelights must be switched on between sunset and sunrise even in brightly lit areas

when your car is parked on a road (or a lay-by on a road) where the speed limit is greater than 30mph

Round 1 Highway Code

Q4

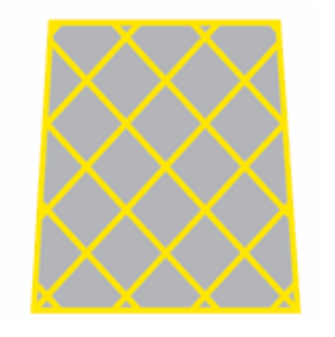

When can you enter a yellow box junction?

You MUST NOT enter the box until your exit road or lane is clear. However, you may enter the box and wait when you want to turn right, and are only stopped from doing so by oncoming traffic, or by other vehicles waiting to turn right. At signalled roundabouts you MUST NOT enter the box unless you can cross over it completely without stopping

Round 1 Highway Code

Q5

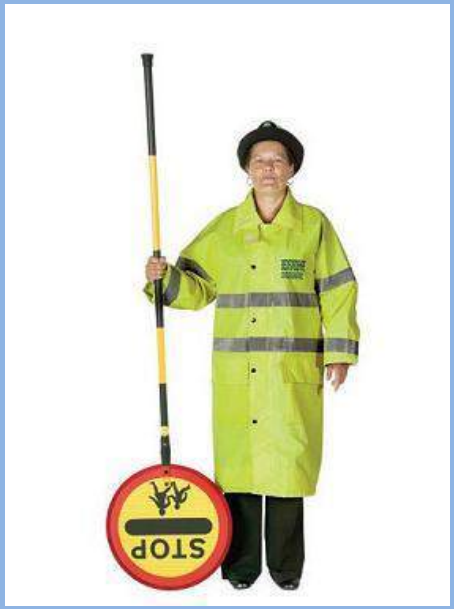

What message is being conveyed?

Not ready to cross pedestrians

Round 1 Highway Code

Q6

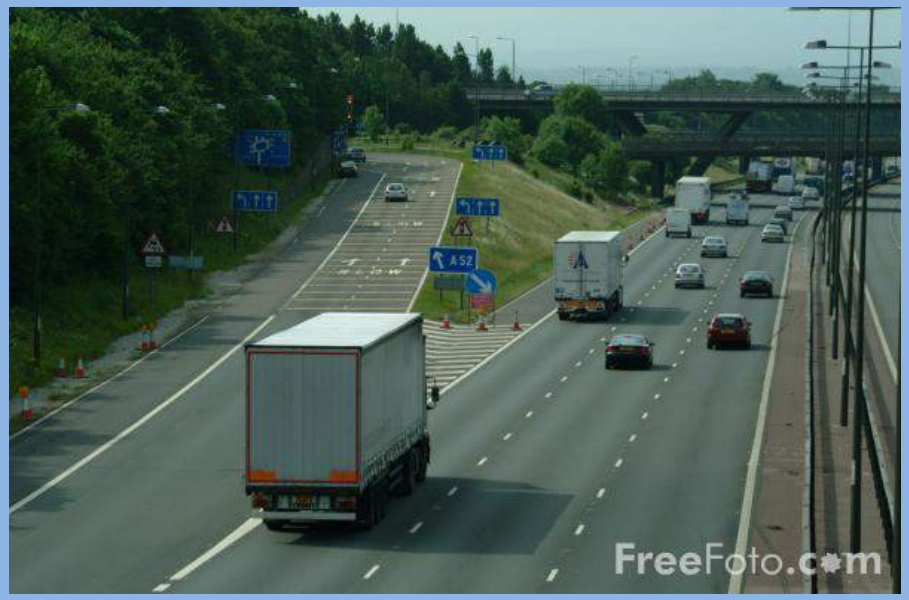

What is the speed limit here for a commercial vehicle over 7500Kg laden weight?

a) 56 mph

b) 60 mph

c) 65 mph

Round 1 Highway Code

Q7

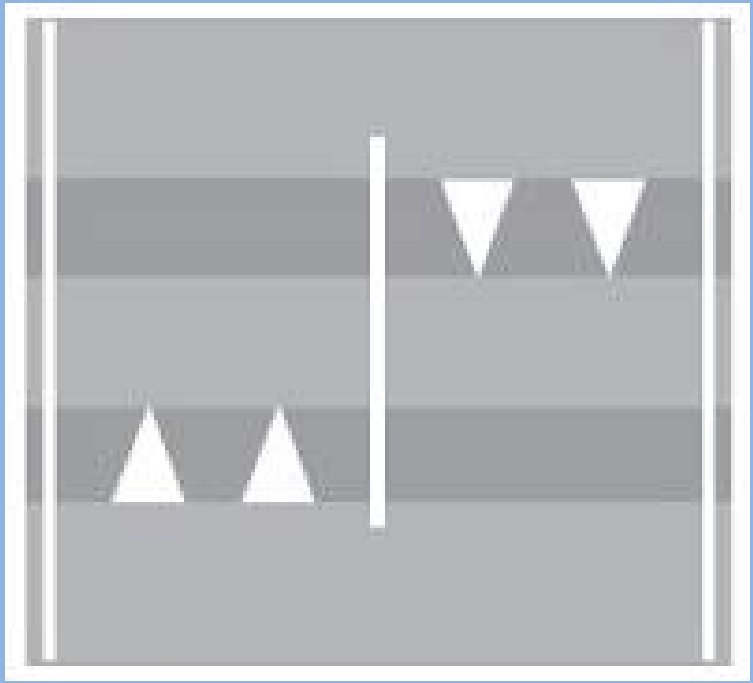

When is it not necessary to have the white triangles painted on the humps?

In a 20 mph zone

Round 1 Highway Code

Q8

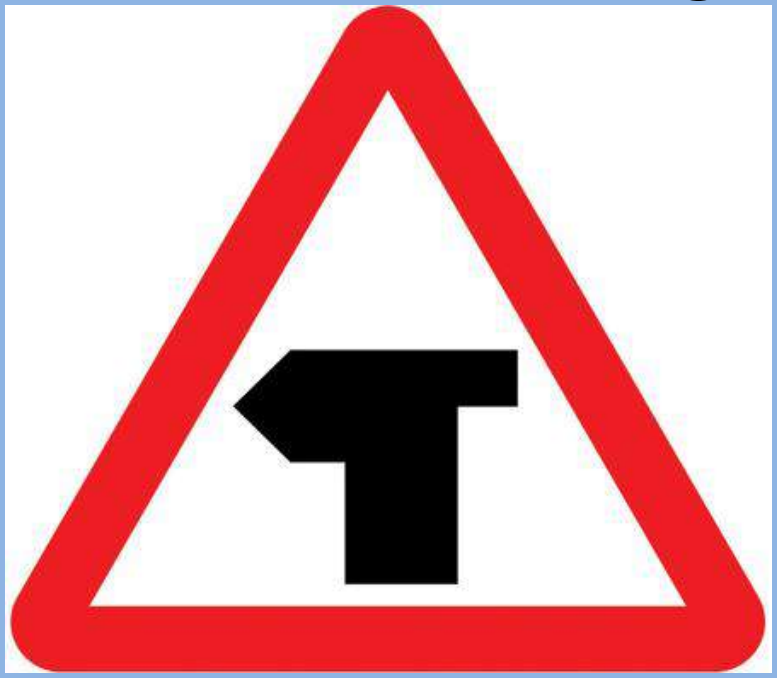

What is the meaning of this sign?

T-junction with priority
over vehicles from the right

Round 1 Highway Code

Q9

How many different coloured studs on motorways and dual carriageways … … …5

White studs mark the lanes or the middle of the road.

Red studs mark the left edge of the road.

Amber studs mark the central reservation of a dual carriageway or motorway.

Green studs mark the edge of the main carriageway at lay-bys and slip roads.

Green/yellow studs indicate temporary adjustments to lane layouts, e.g. where road works are taking place.

Round 1 Highway Code

Q10

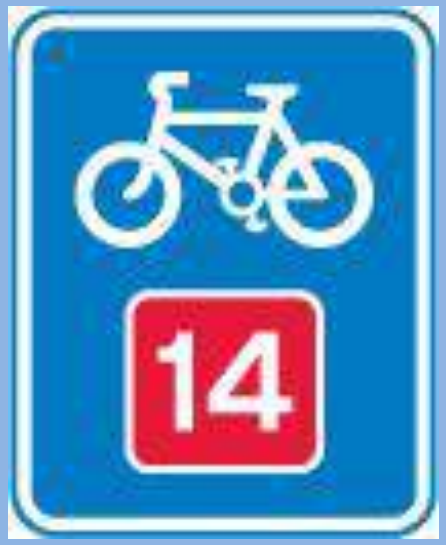

What information does this convey and to whom?

Cycle route number 14

Round 2 Roadcraft

Round 2 Roadcraft

Q1

How many types of hazard are there?

Round 2 Roadcraft

Q2

In a front wheel drive car, you will increase understeer if you:

Round 2 Roadcraft

Q3

What are the 4 key principles for safe cornering?

Round 2 Roadcraft

Q4

What effect on braking does doubling your speed have?

Round 2 Roadcraft

Q5

What is red mist?

Round 2 Roadcraft

Q6

What is acceleration sense?

Round 2 Roadcraft

Q7

What are the causes of a skid?

Round 2 Roadcraft

Q8

What facilities do you have to warn other users of your presence?

Round 2 Roadcraft

Q9

What is the guiding rule to determine safe speed?

Round 2 Roadcraft

Q10

What is the safe distance to follow another vehicle?

Round 2 Roadcraft

Roadcraft answers

Round 2 Roadcraft

Q1

How many types of hazard are there?

3

Fixed – road junctions, roundabouts

Moving – other vehicles, people, bicycles, horses

Variable – weather conditions

Round 2 Roadcraft

Q2

In a front wheel drive car, you will increase understeer if you:

Enter the bend too fast

Apply too much power in the bend

Steer too sharply

Round 2 Roadcraft

Q3

What are the 4 key principles for safe cornering?

Your vehicle should be in the correct position on the approach

You should be travelling at the correct speed for the corner or bend

Correct gear for the speed

Should be able to stop safely within the distance you can see to be clear

Round 2 Roadcraft

Q4

What effect on braking does doubling your speed have?

Quadruples the braking distance

Round 2 Roadcraft

Q5

What is red mist?

Concentrating on a specific point and being oblivious to the surrounding

Round 2 Roadcraft

Q6

What is acceleration sense?

The ability to vary vehicle speed in response to changing road and traffic conditions by the accurate use of the accelerator

Round 2 Roadcraft

Q7

What are the causes of a skid?

Driving too fast

Harsh acceleration

Excessive or sudden braking

Coarse steering

Round 2 Roadcraft

Q8

What facilities do you have to warn other users of your presence?

Horn

Lights

Hand signals

Round 2 Roadcraft

Q9

What is the guiding rule to determine safe speed?

You should be able to stop within the distance you can see on your side of the road in a straight line

Round 2 Roadcraft

Q10

What is the safe distance to follow another vehicle?

The two second rule

Round 3 Road signs

Round 3 Road signs

Q1

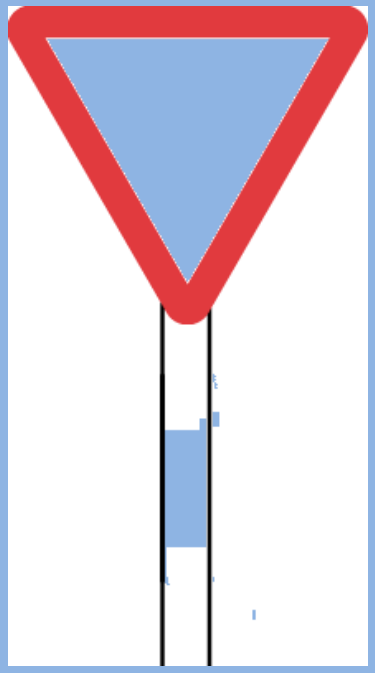

What is this road sign?

Round 3 Road signs

Q2

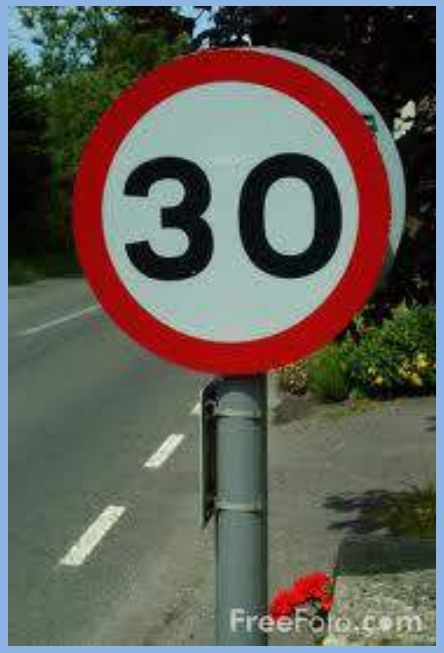

Why are there 30mph repeaters in some villages

Round 3 Road signs

Q3

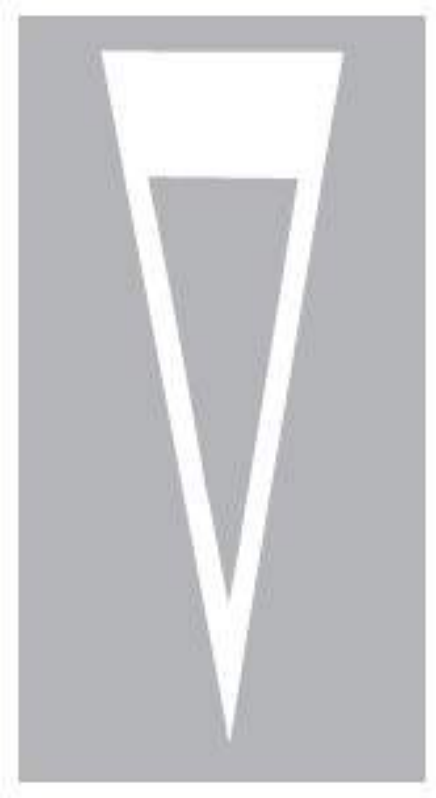

What are the signs specific to this road marking?

Round 3 Road signs

Q4

The letter C in a circle has 2 meanings. What are they?

Round 3 Road signs

Q5

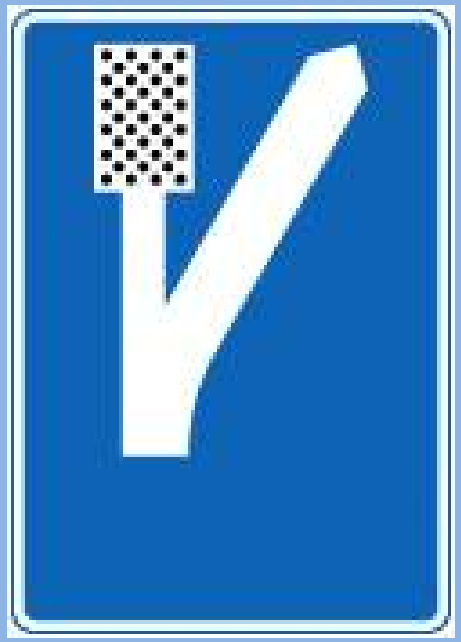

What is this sign and where would you expect to see it?

Round 3 Road signs

Q6

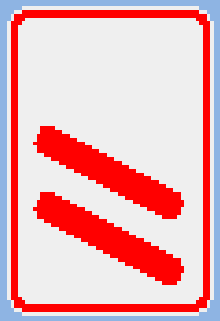

This sign means

a) 200 yards to exit for primary route

b) 200 yards from concealed level crossing

c) 200 yards exit to Motorway

Round 3 Road signs

Q7

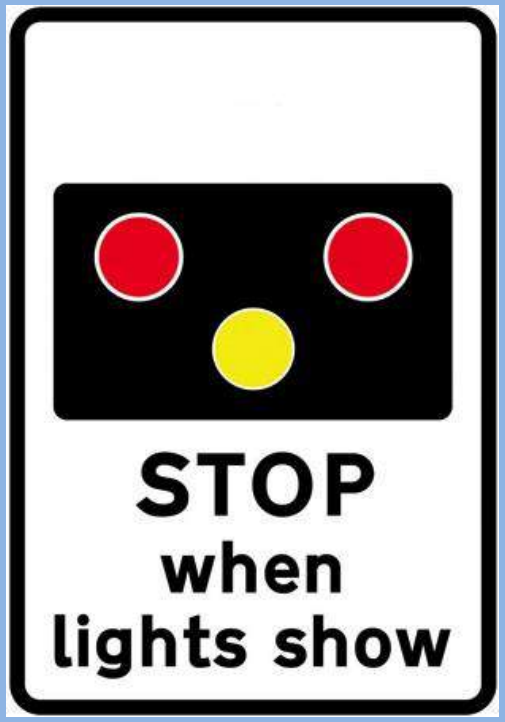

Name where you would see this sign

Round 3 Road signs

Q8

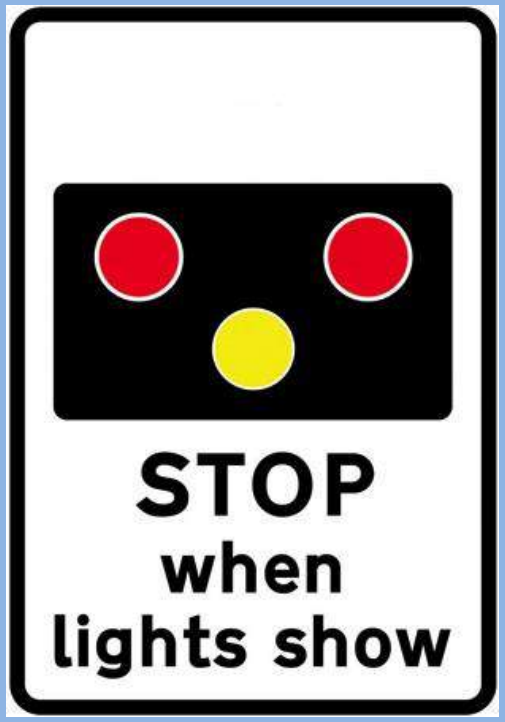

and what is the light sequence?

Round 3 Road signs

Q9

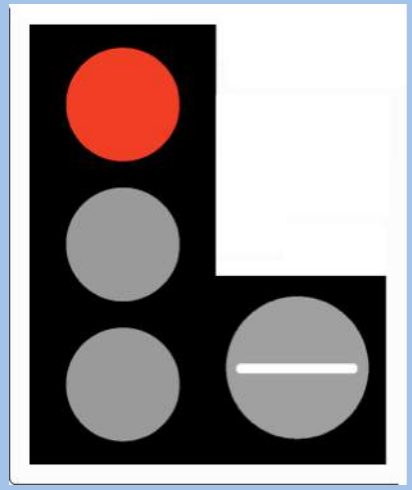

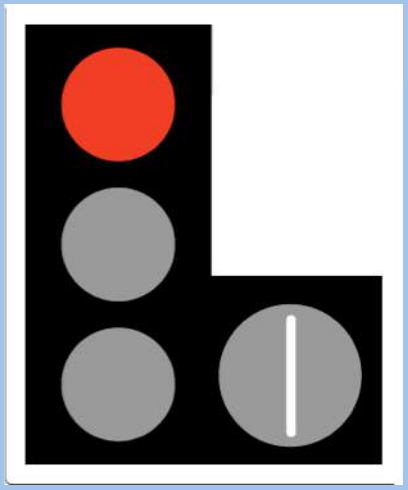

The white horizontal line changes to vertical. What action can take place?

Round 3 Road signs

Answers

Round 3 Road signs

Q1

What is this road sign?

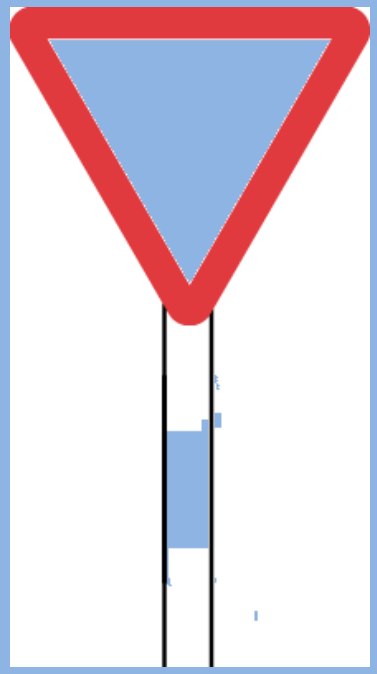

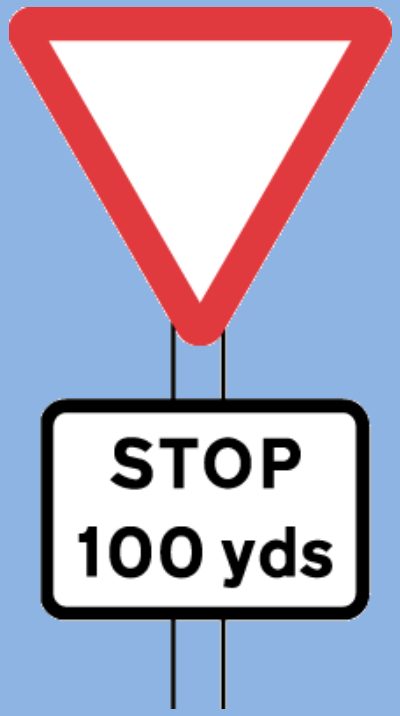

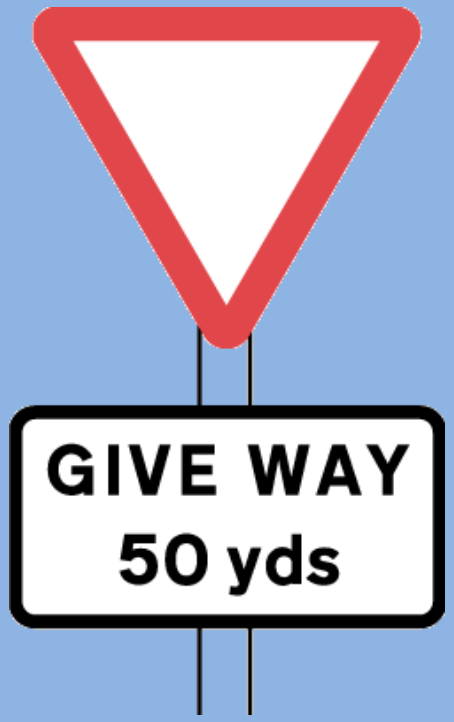

Warning of STOP or GIVE WAY ahead

Round 3 Road signs

Q2

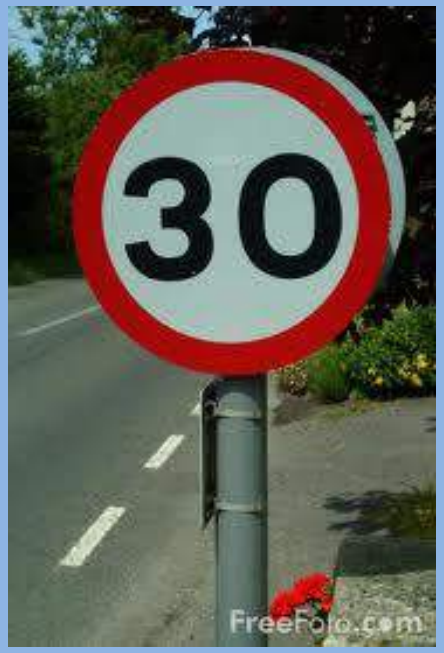

Why are there 30mph repeaters in some villages

No street lights

Round 3 Road signs

Q3

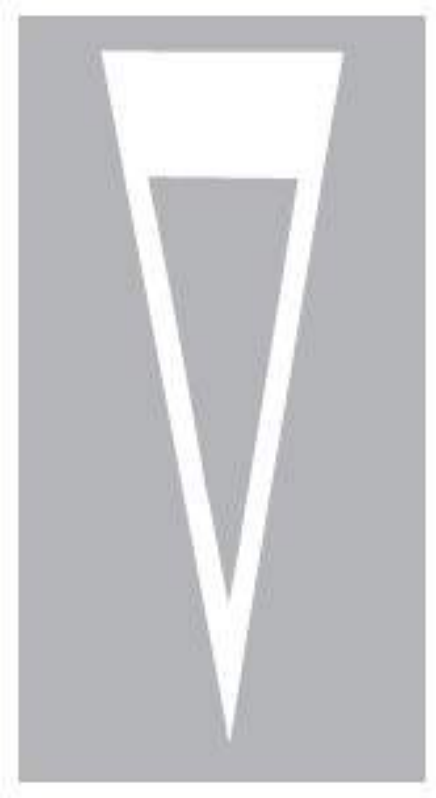

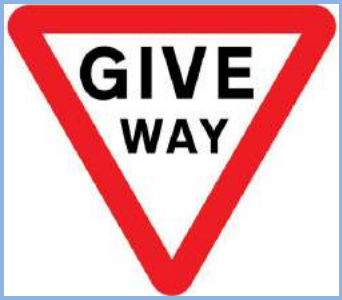

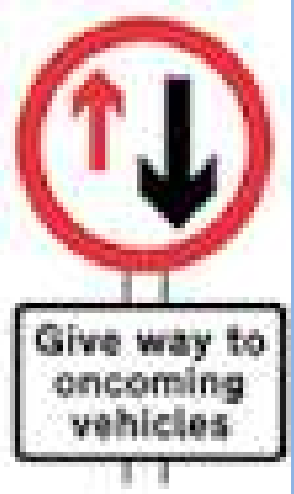

What are the signs specific to this road marking?

Give priority to
vehicles from opposite direction

Round 3 Road signs

Q4

The letter C in a circle has 2 meanings. What are they?

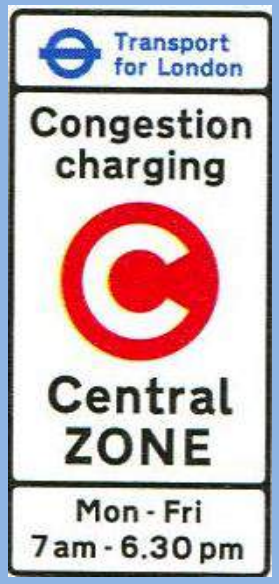

Congestion charge zone

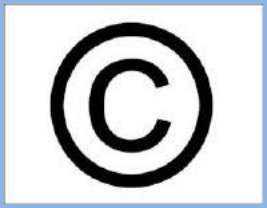

Copyright

Round 3 Road signs

Q5

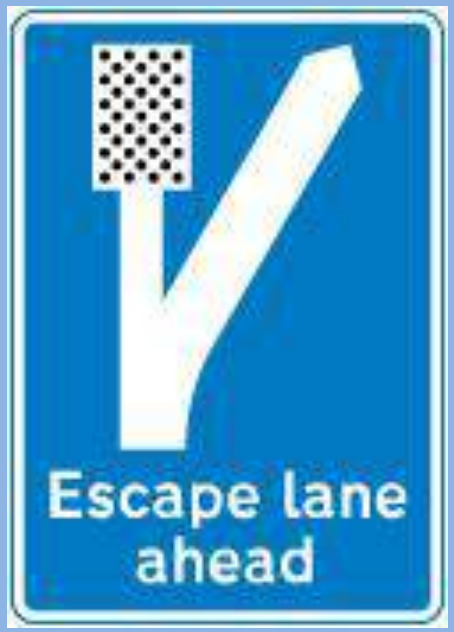

What is this sign and where would you expect to see it?

Escape lane on a
steep hill down

Round 3 Road signs

Q6

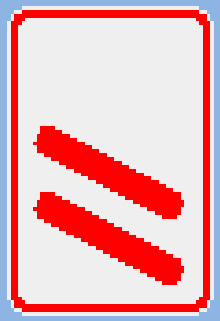

This sign means

a) 200 yards to exit for primary route

b) 200 yards from concealed level crossing

c) 200 yards exit to Motorway

Round 3 Road signs

Q6

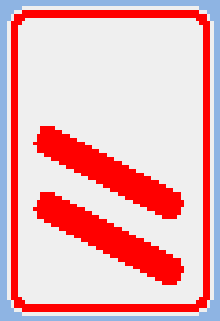

This sign means

a) 200 yards to exit for primary route

b) 200 yards from concealed level crossing

c) 200 yards exit to Motorway

Round 3 Road signs

Q8

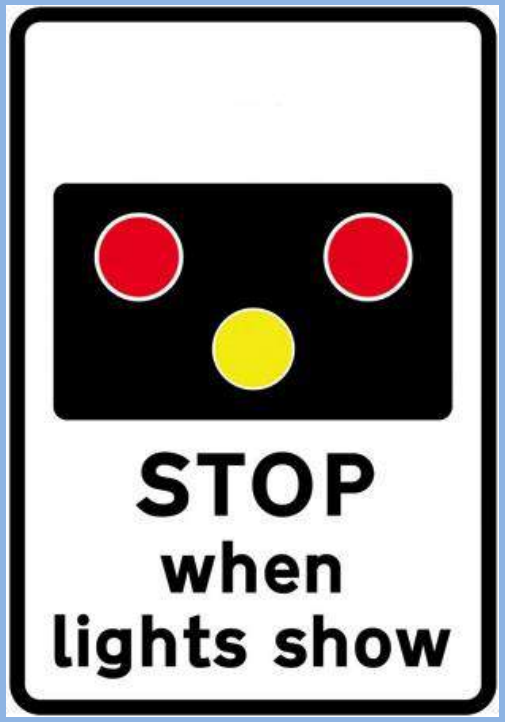

Name where you would see this sign

Fire station

Ambulance station

Aircraft crossing

Railway crossing

Swing or lift bridge

Round 3 Road signs

Q8

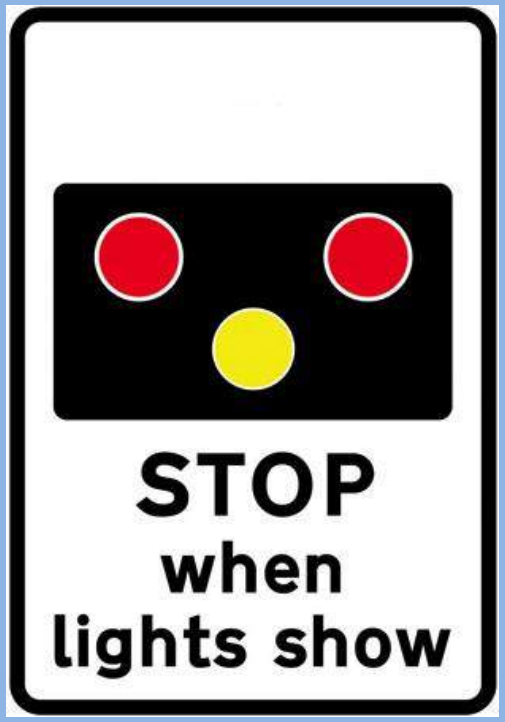

And what is the light sequence

AMBER on for 2 to 3 seconds

Both RED on for 1 to 2 seconds which then changes to

RED lights flash alternately

Round 3 Road signs

Q10

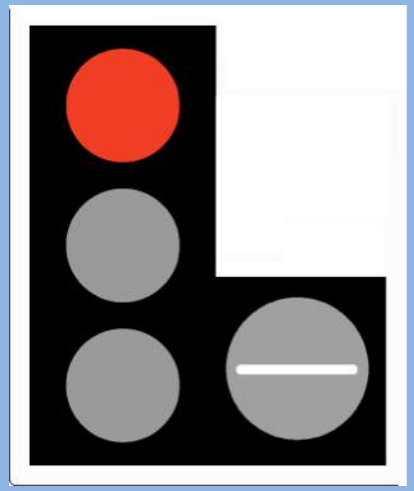

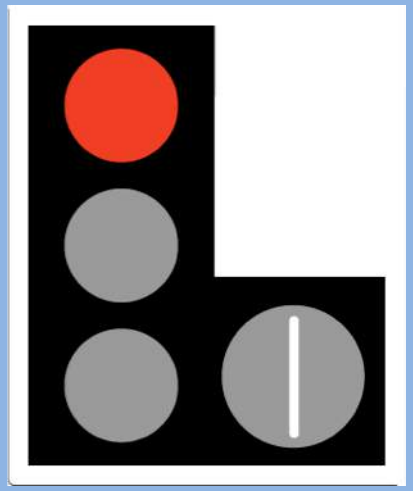

The white horizontal line changes to vertical. What action can take place?

Trams can proceed

Round 3 Road signs

Q10

Alternative directions

Trams turn left

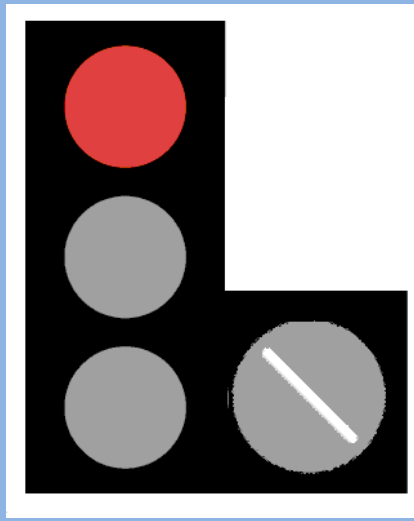

Trams turn right

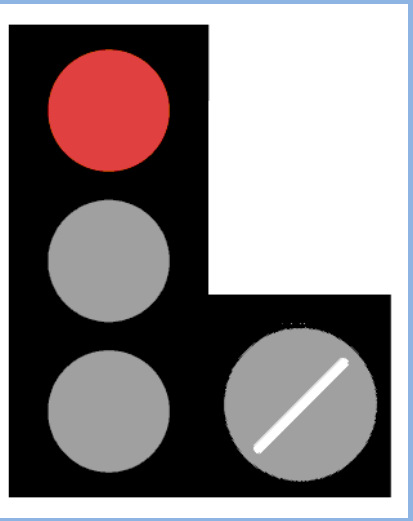

Round 4 Car Marques

Round 4 Car Marques

Q1

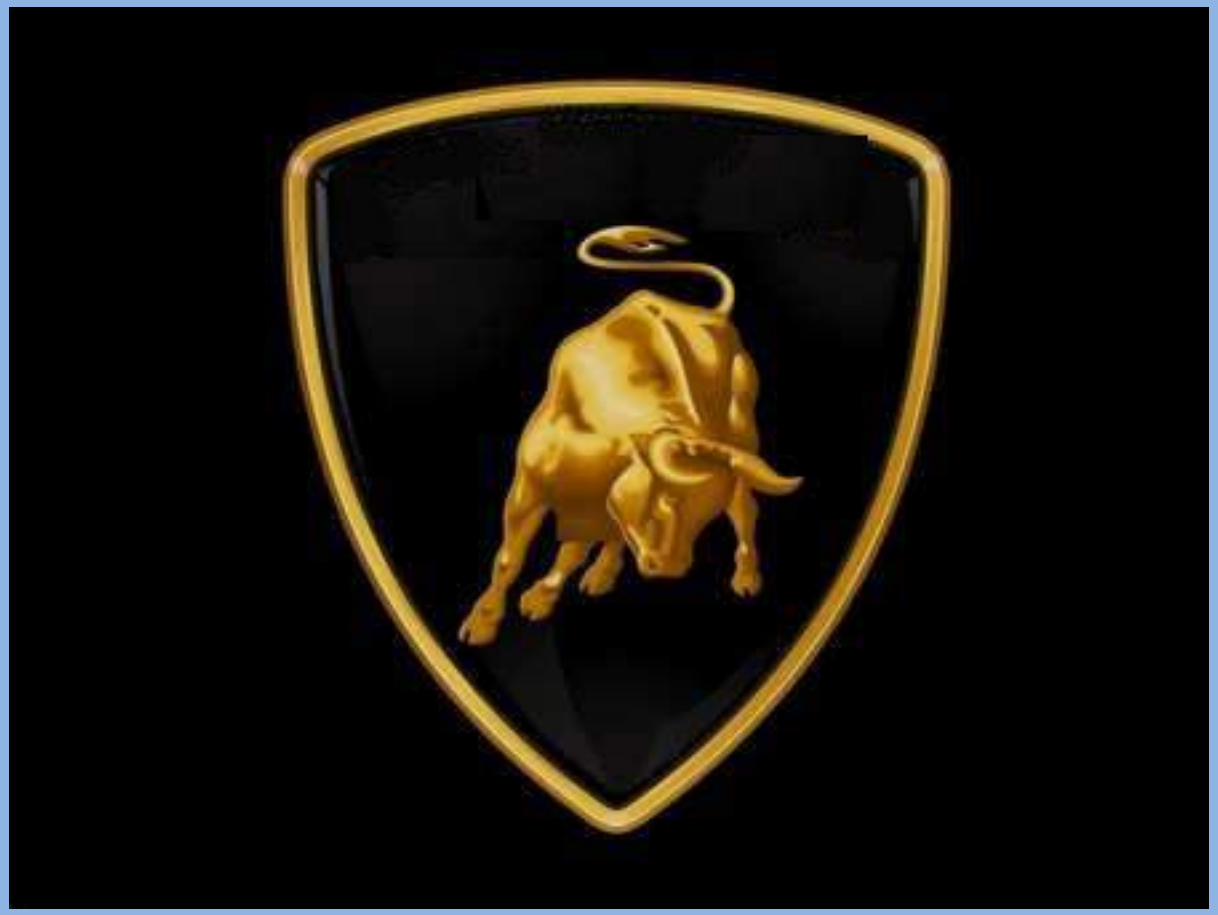

Round 4 Car Marques

Q2

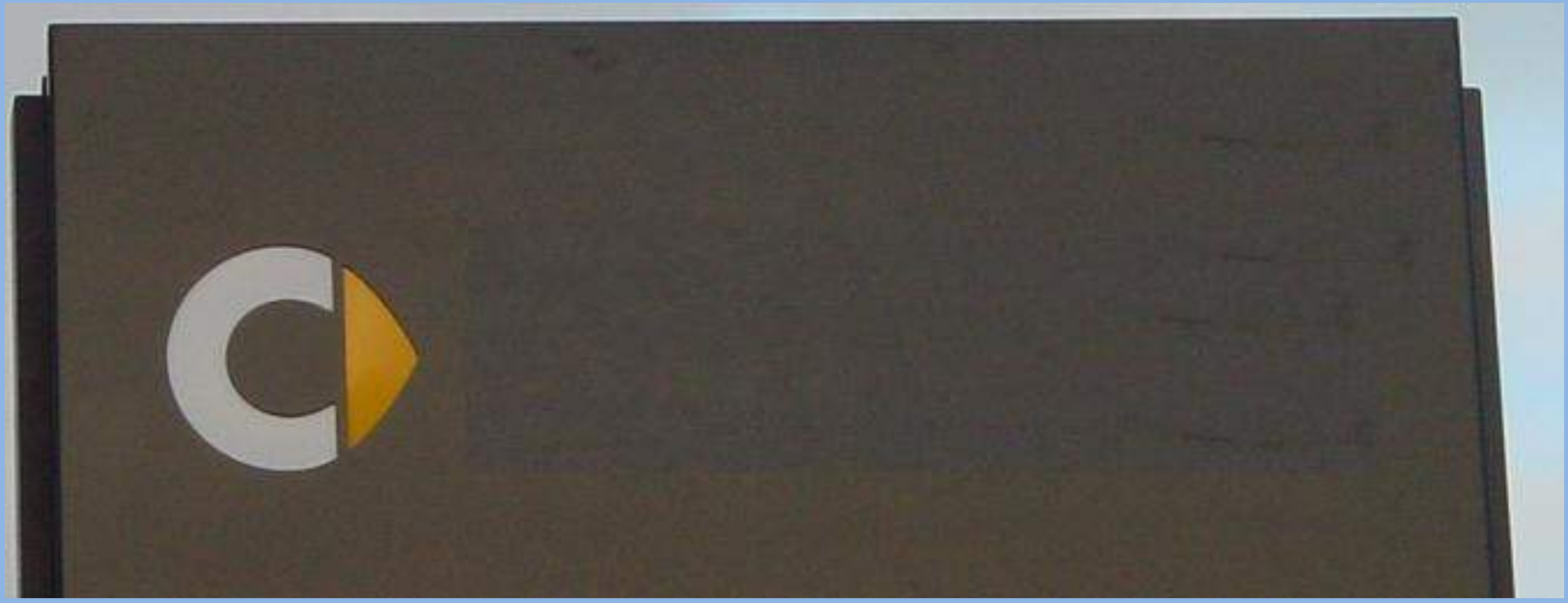

Round 4 Car Marques

Q3

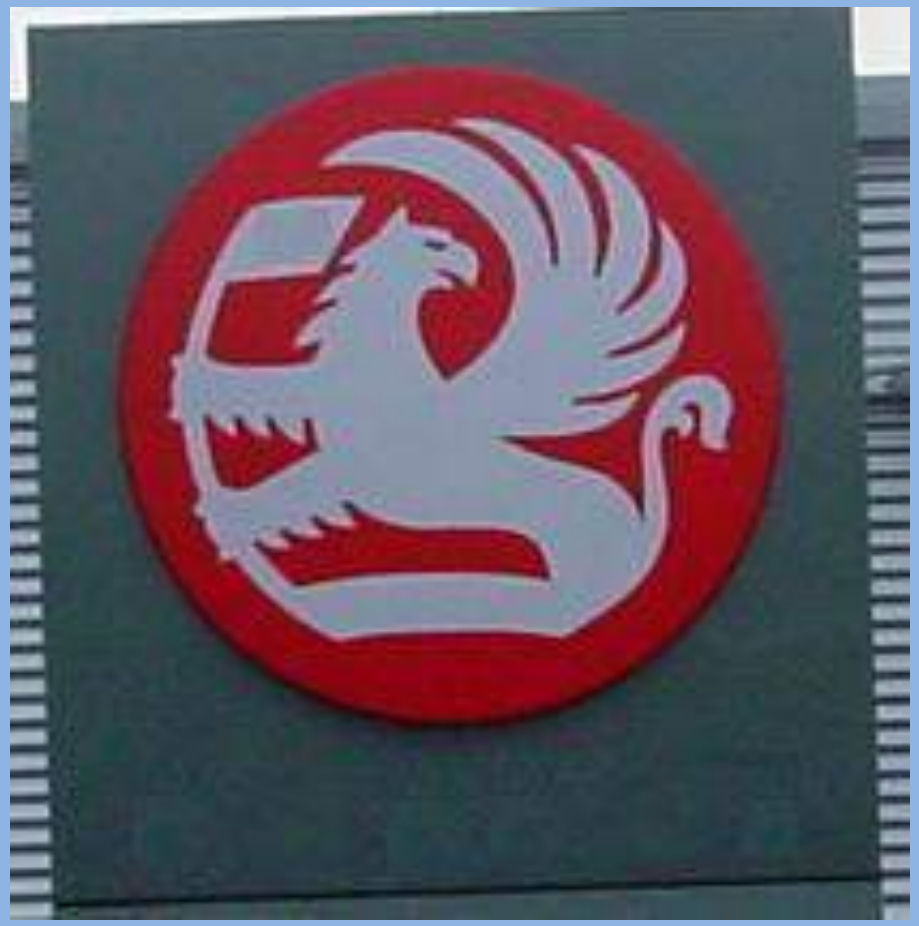

Round 4 Car Marques

Q4

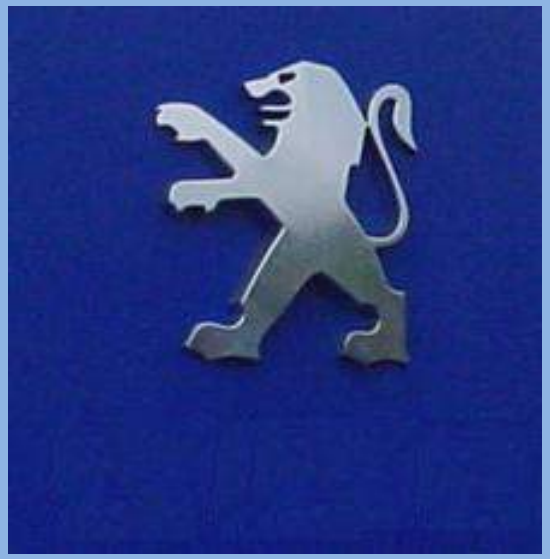

Round 4 Car Marques

Q5

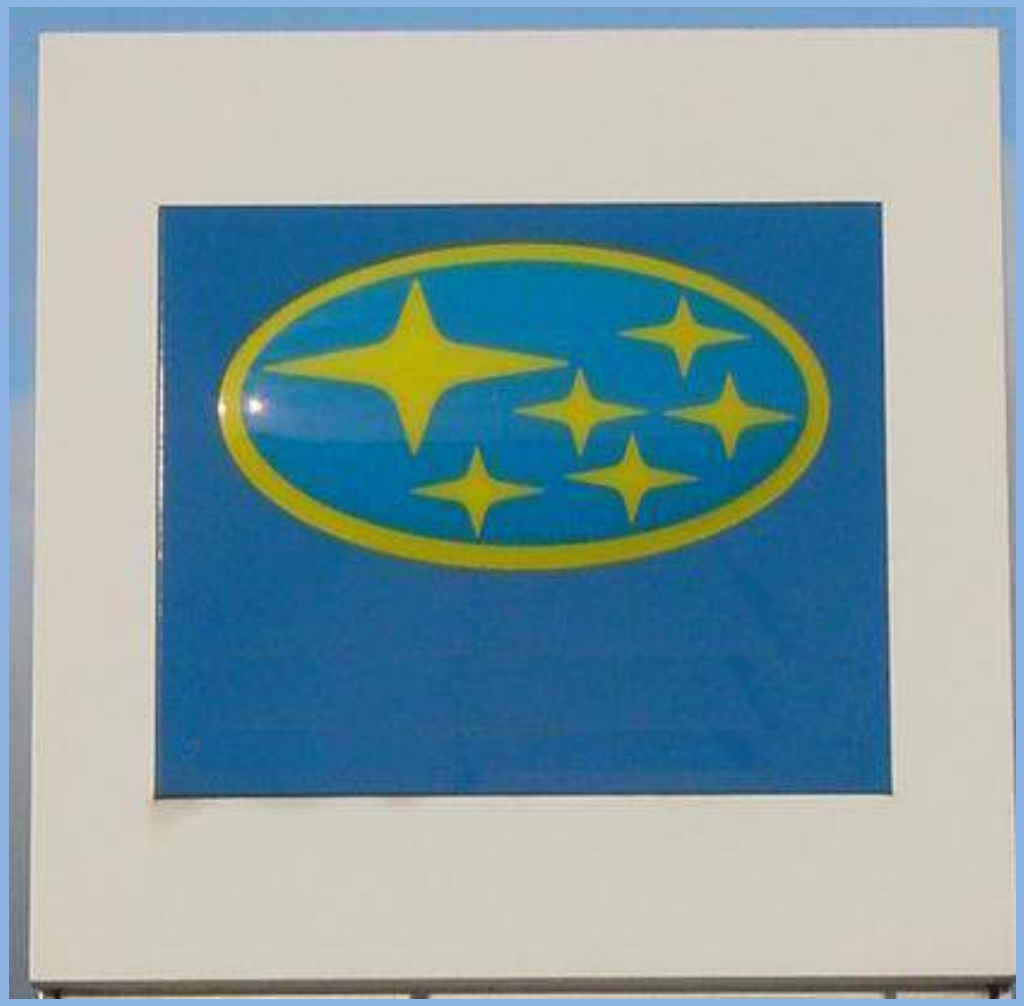

Round 4 Car Marques

Q6

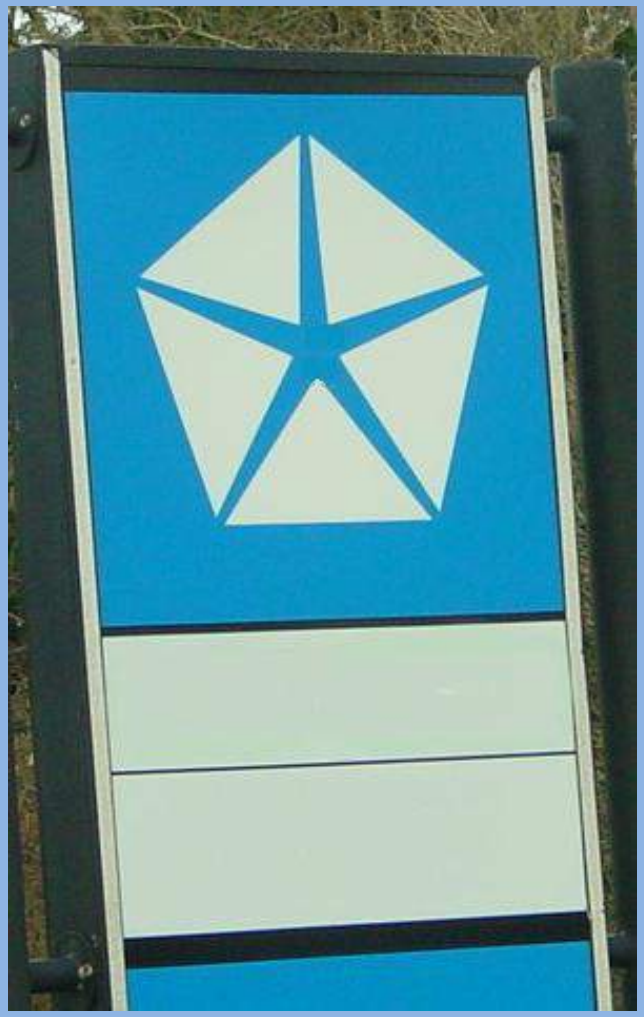

Round 4 Car Marques

Q7

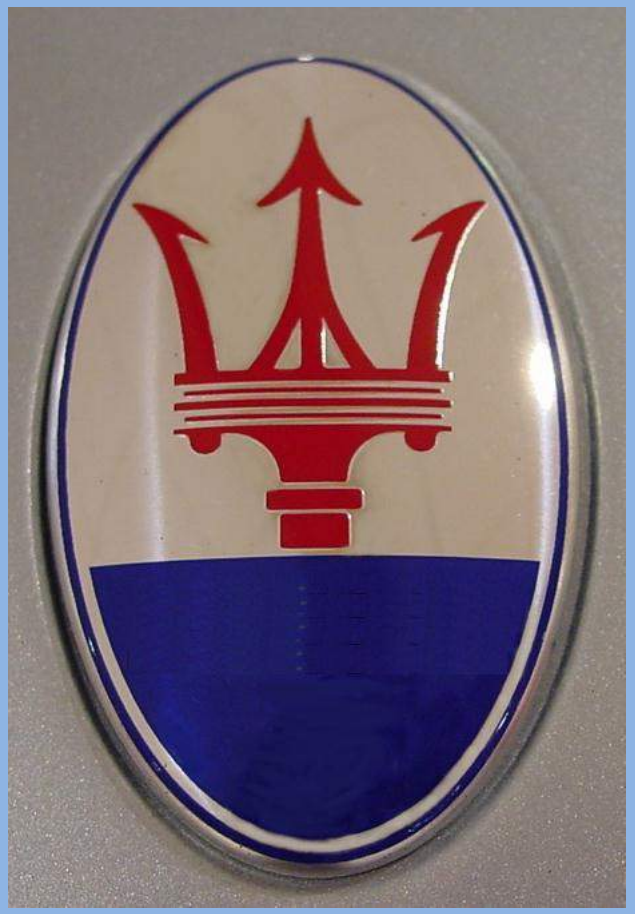

Round 4 Car Marques

Q8

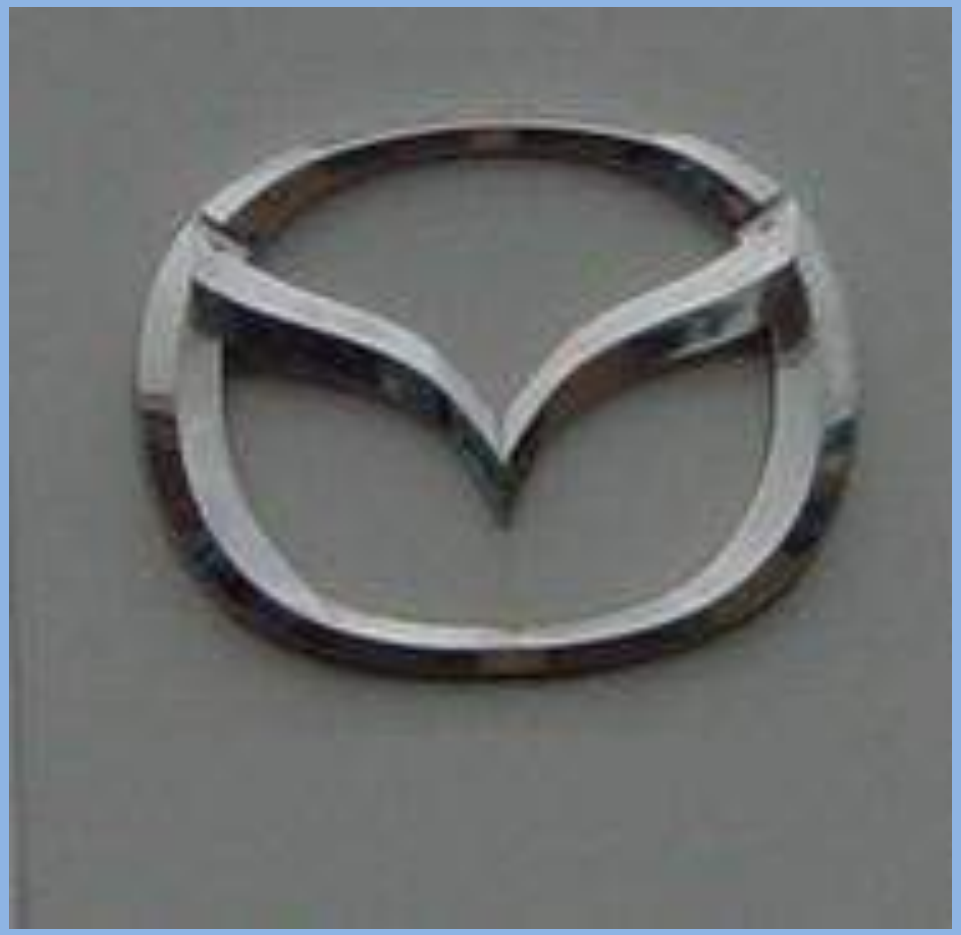

Round 4 Car Marques

Q9

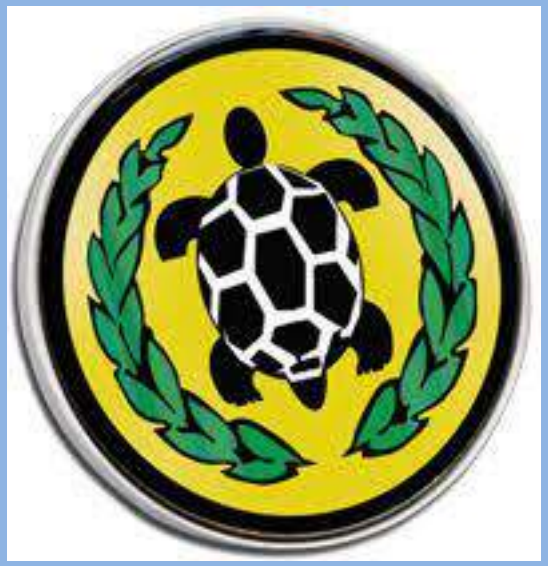

Round 4 Car Marques

Q10

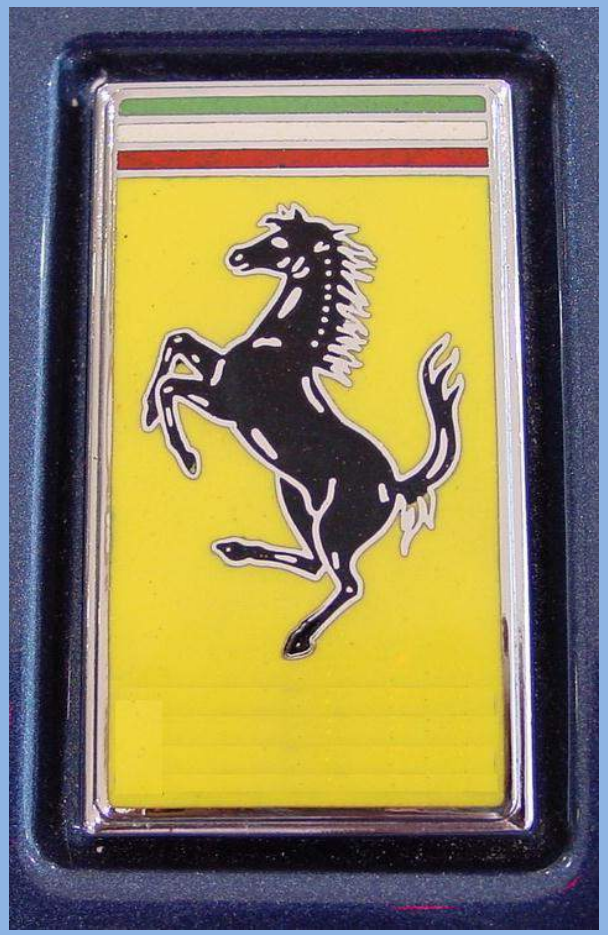

Round 4 Car Marques

Answers

Round 4 Car Marques

Q1

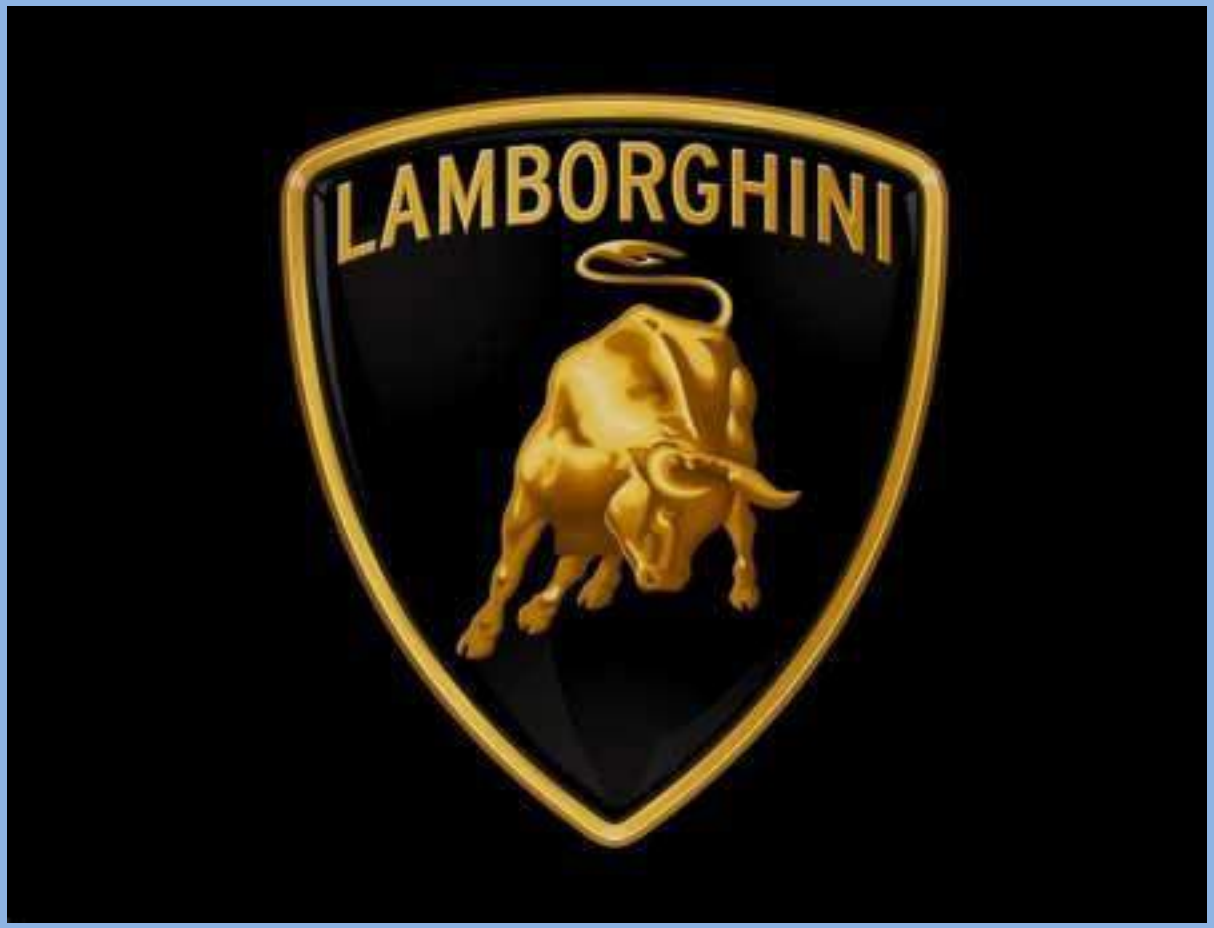

Round 4 Car Marques

Q2

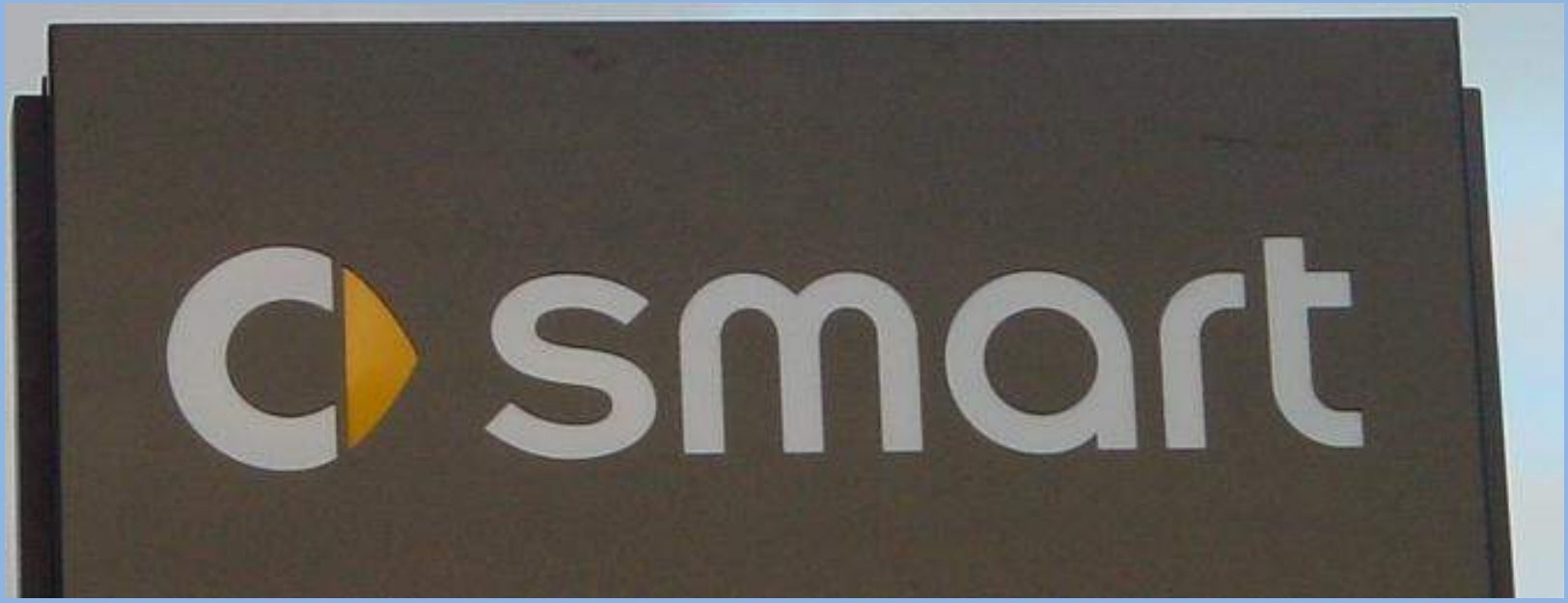

Round 4 Car Marques

Q3

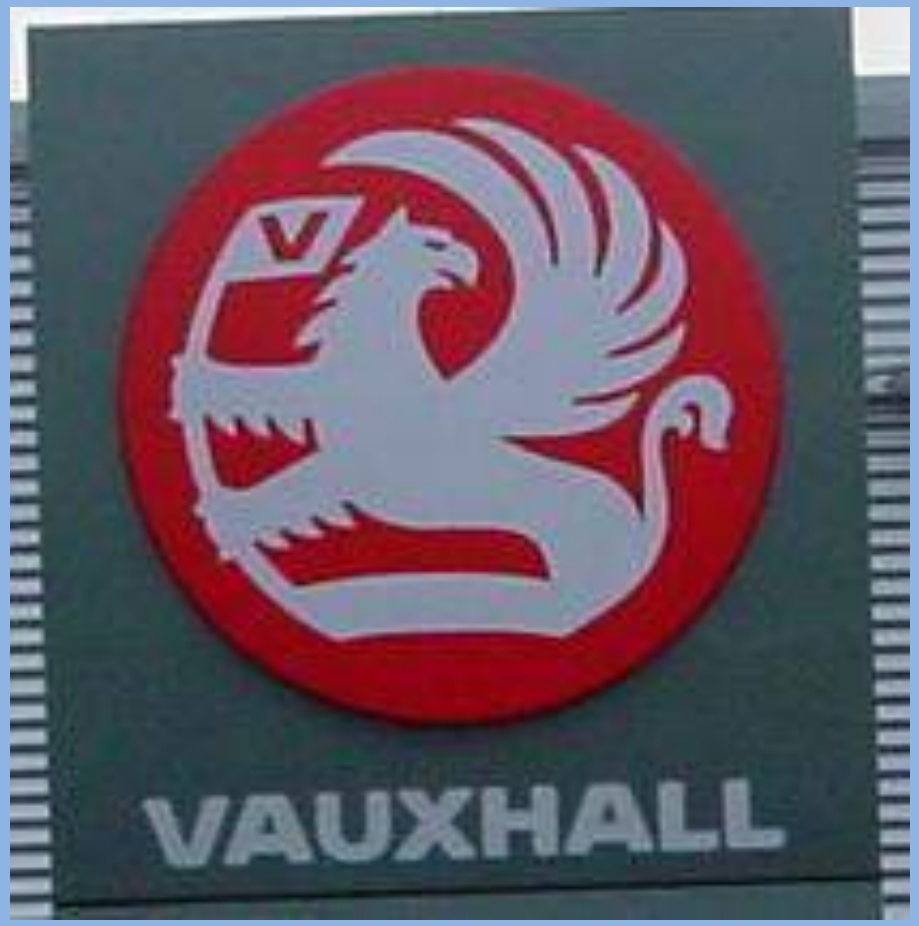

Round 4 Car Marques

Q4

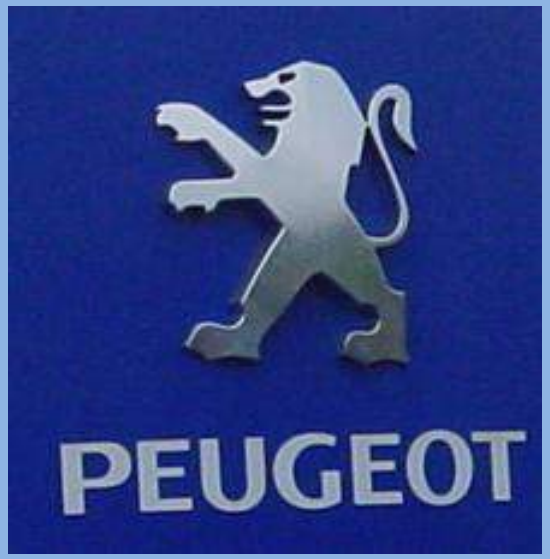

Round 4 Car Marques

Q5

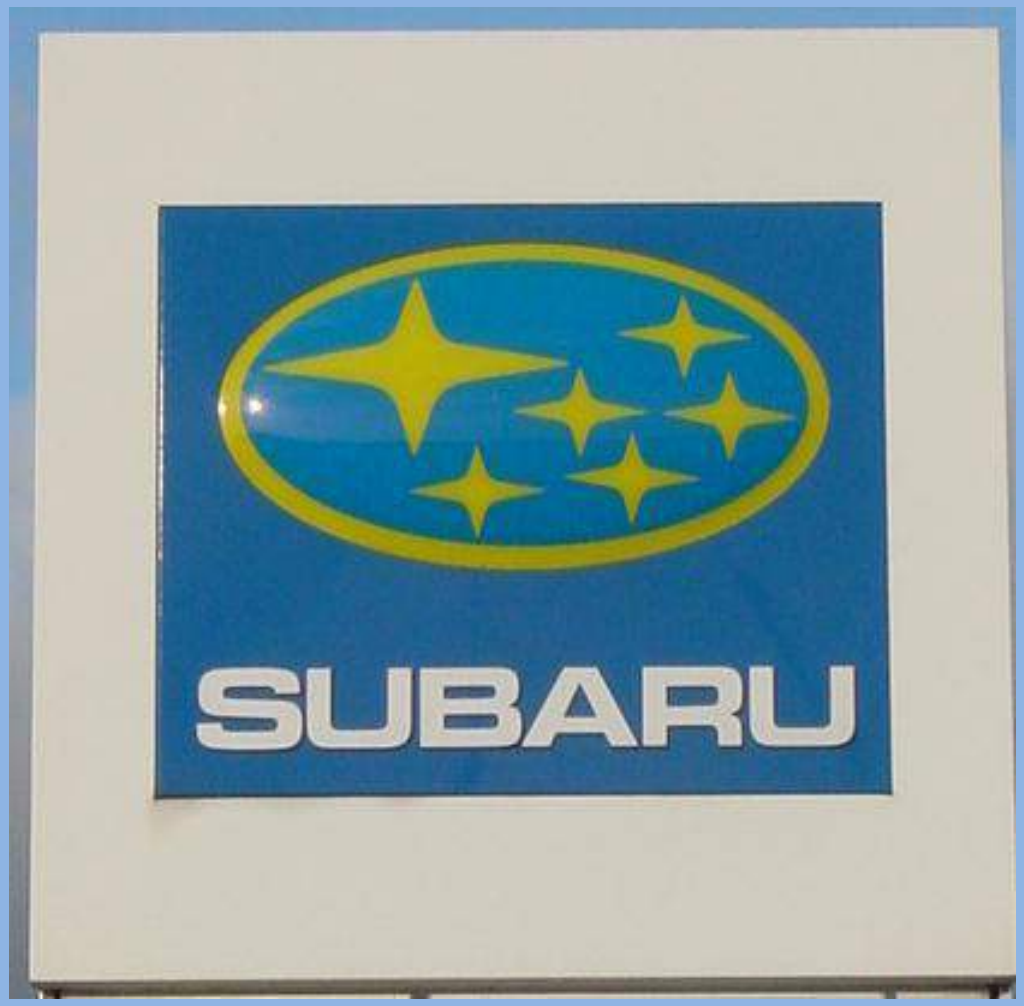

Round 4 Car Marques

Q6

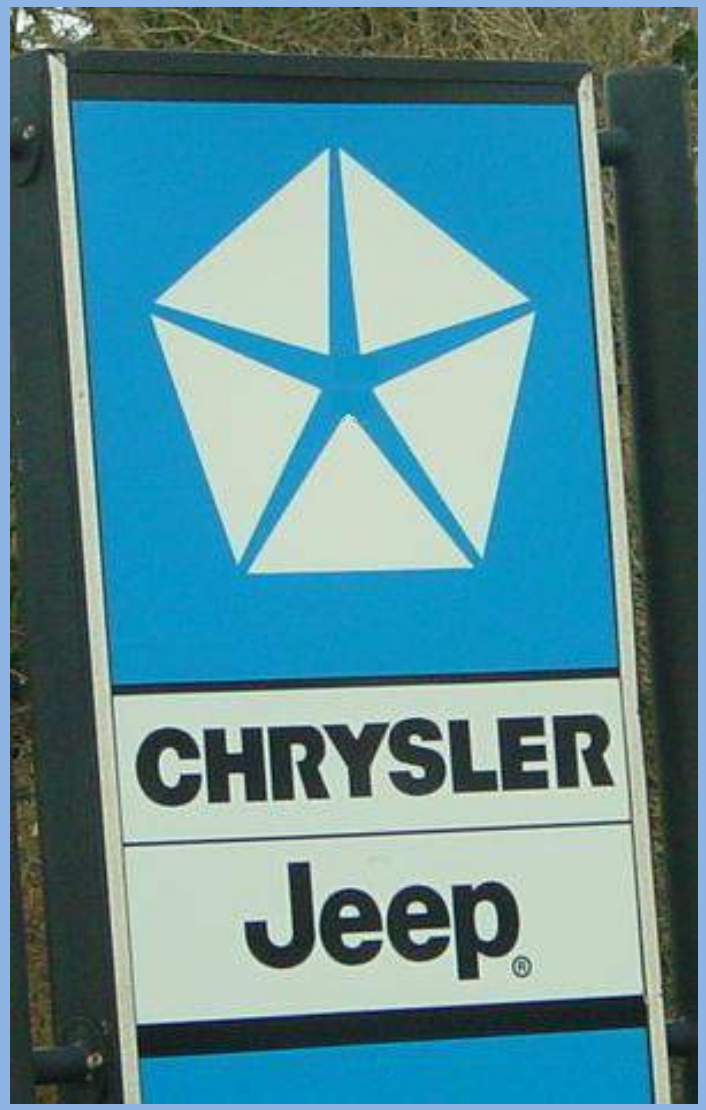

Round 4 Car Marques

Q7

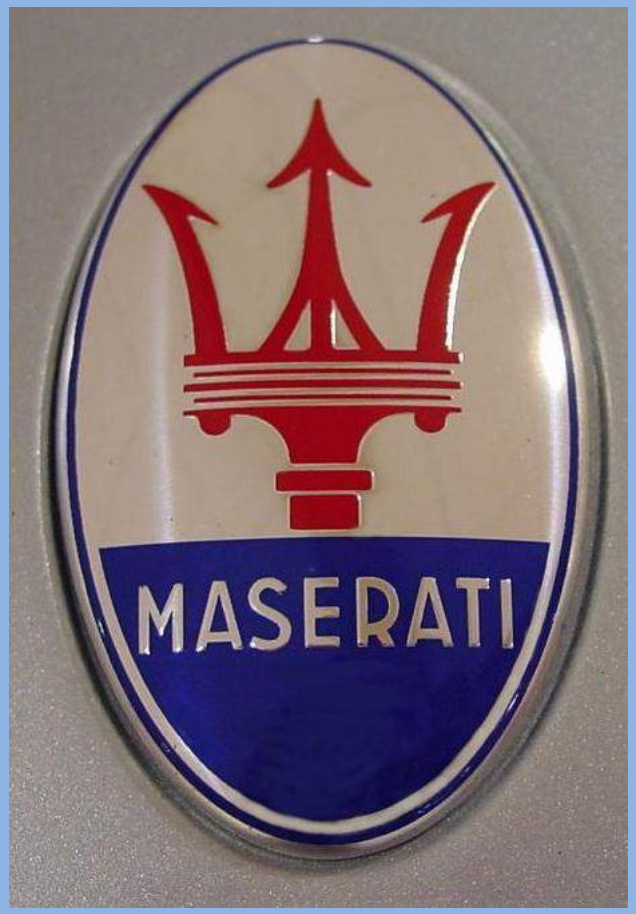

Round 4 Car Marques

Q8

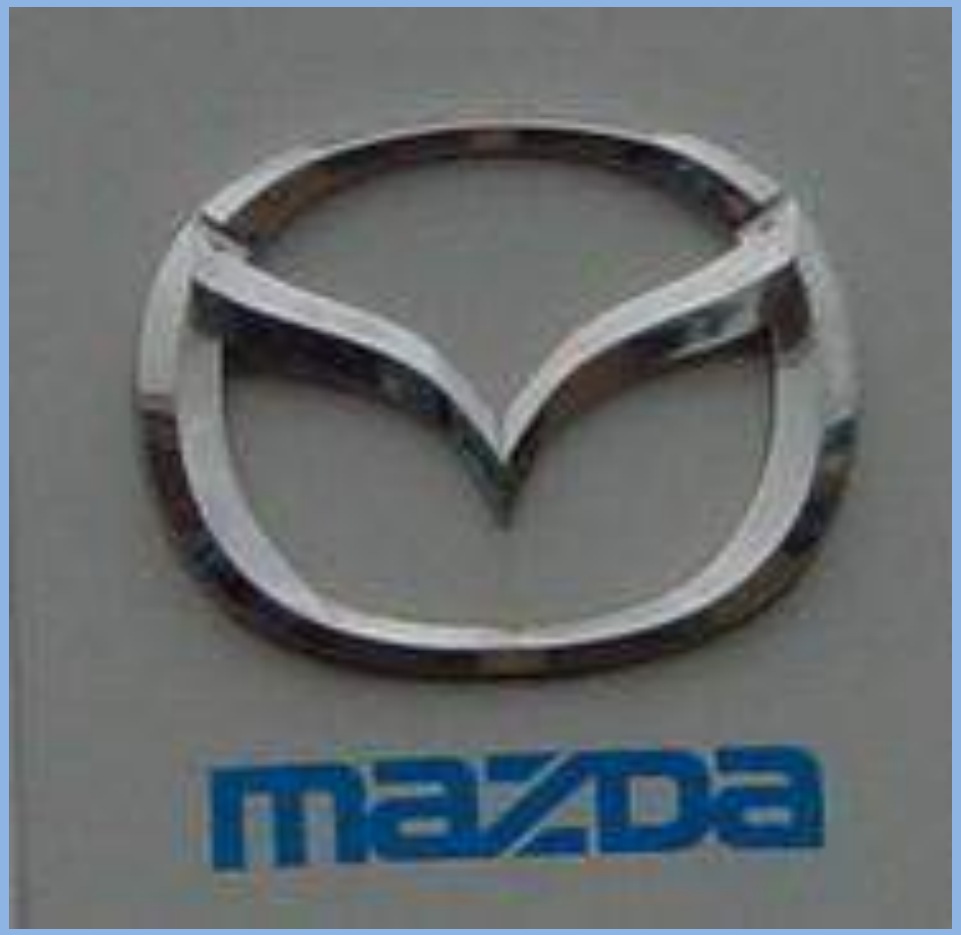

Round 4 Car Marques

Q9

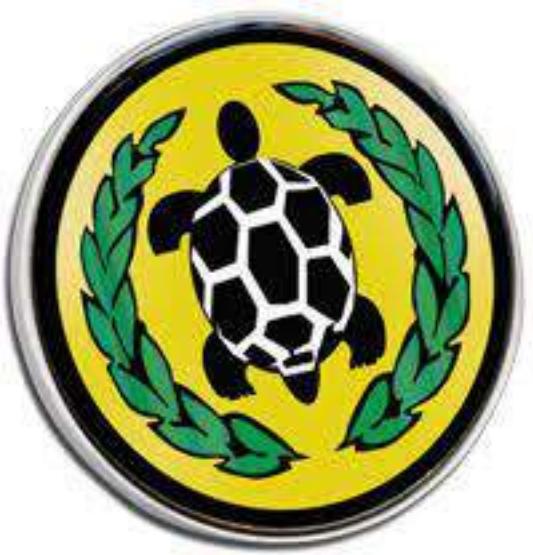

Gordon Keeble

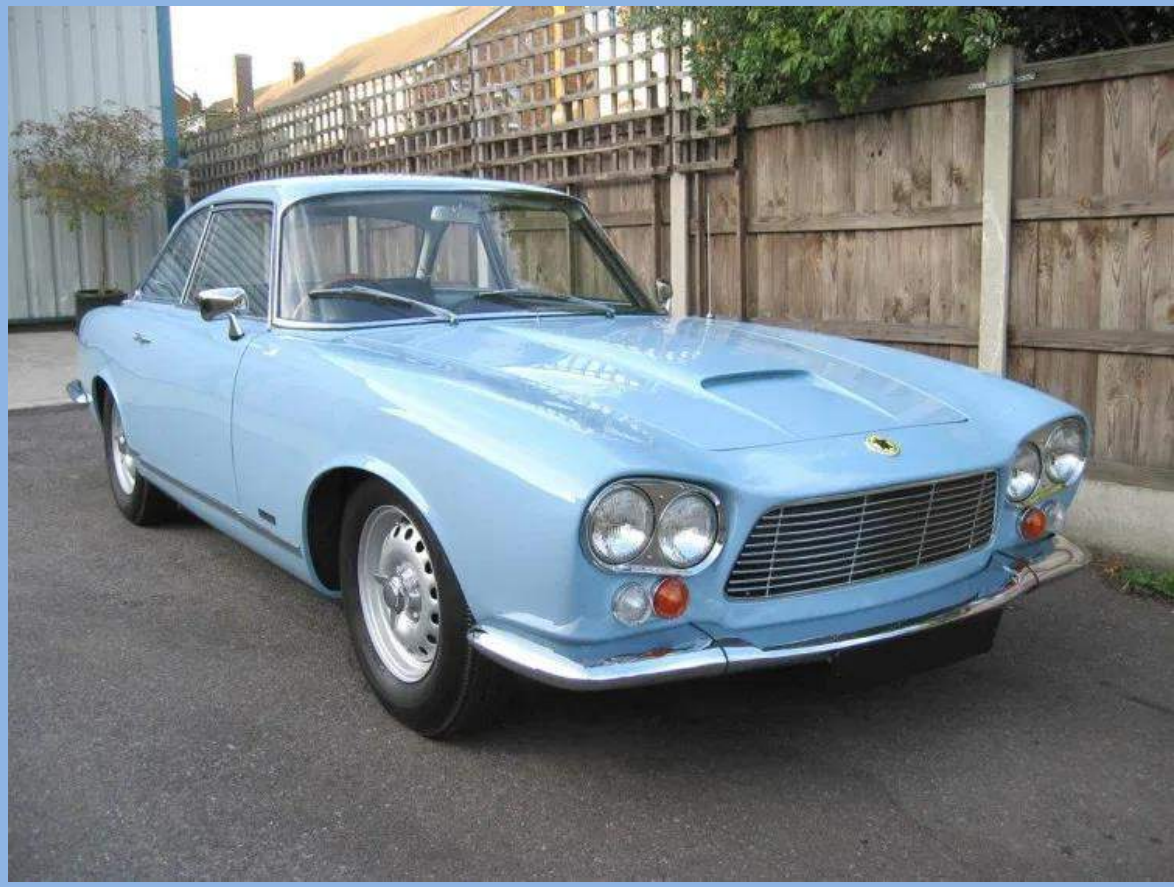

Round 4 Car Marques

Q10

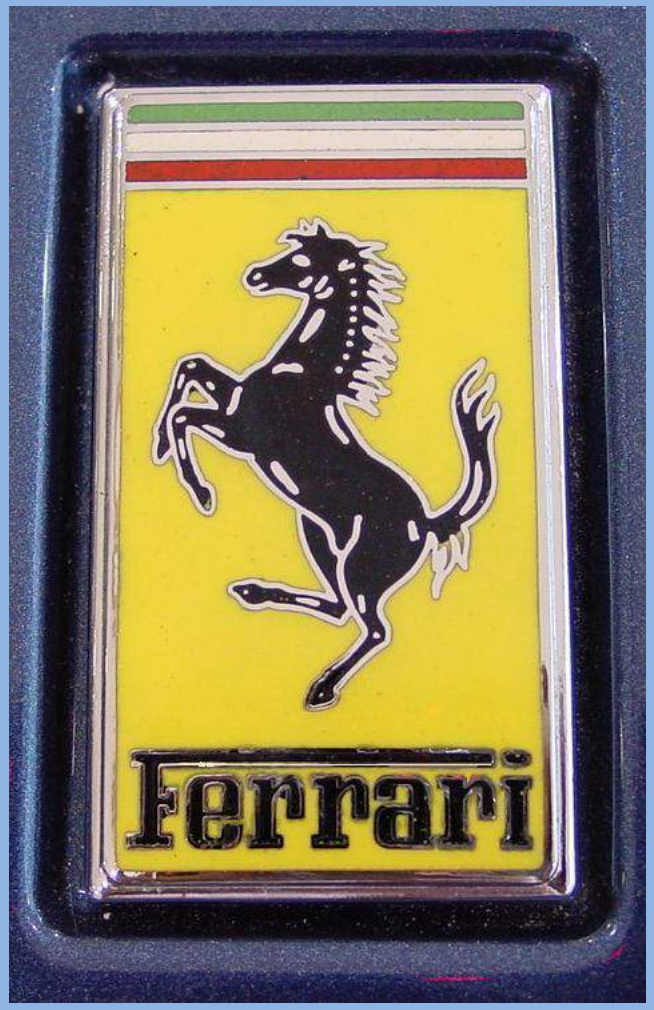